Name_____

Homework Week 11 Monday

1) Solve. Show your work.

$5\overline{)72}$

2) Mrs. Duncan has 35 notebooks in her office. Each notebook has 64 pages. How many pages are there in all of the notebooks together?

3)

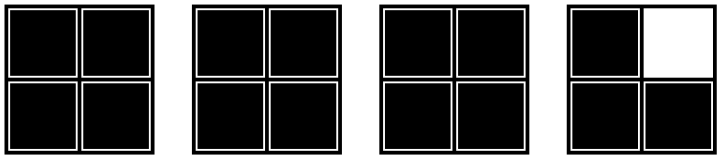

Label the Mixed Number AND Improper Fraction.

Mixed #:_____ Improper Fraction_____

4)

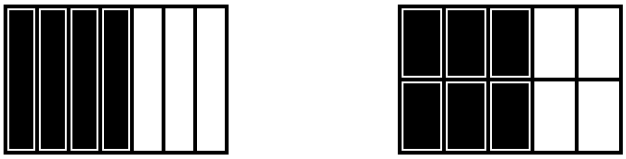

Compare using <, >, or =. Prove

5) Mrs. Henderson' classroom has 4 rows of desks. There are 6 desks in each row. Draw an array showing the number of desks in the room.

6) Write a complete fact family for problem #5.

7)

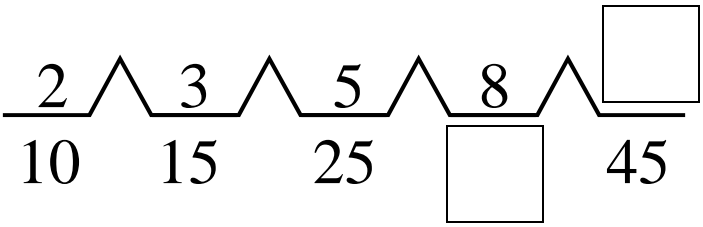

Complete the bridge map.

rf:_____

8) Complete the table.

dimes	2	7	36	70
pennies	20	70		